ASVAB-SECTION-9 Q&As

ASVAB Section Nine : Assembling Objects

Pass ASVAB ASVAB-SECTION-9 Exam with 100% Guarantee

Free Download Real Questions & Answers **PDF** and **VCE** file from:

https://www.geekcert.com/asvab-section-9.html

100% Passing Guarantee
100% Money Back Assurance

Following Questions and Answers are all new published by ASVAB Official Exam Center

- **Instant Download** After Purchase
- **100% Money Back** Guarantee
- **365 Days** Free Update
- **800,000+** Satisfied Customers

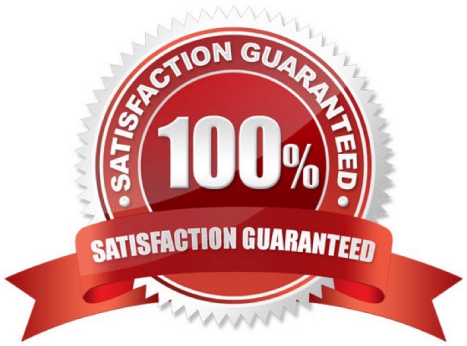

QUESTION 1

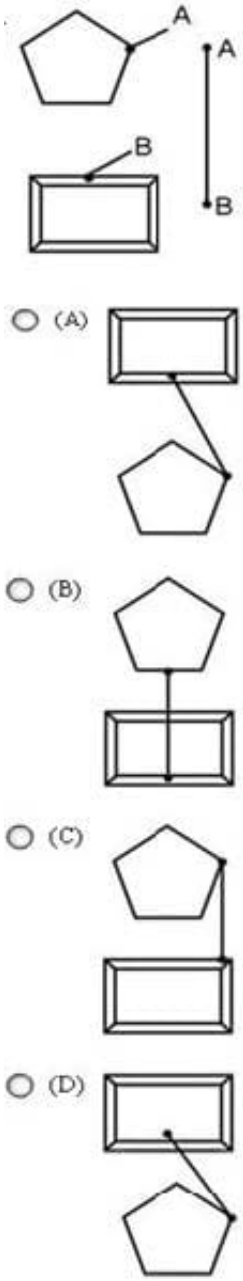

Determine which of the choices best solves the problem shown in the first picture. The problem is presented in the first drawing and the remaining four drawings are possible solutions.

A. Option A

B. Option B

C. Option C

D. Option D

Correct Answer: D

QUESTION 2

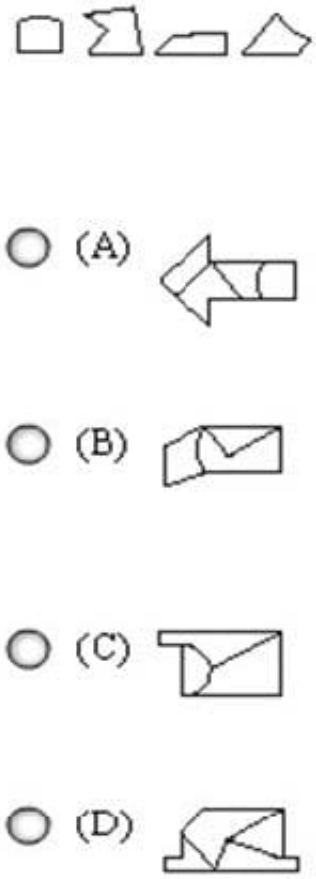

Determine which of the choices best solves the problem shown in the first picture. The problem is presented in the first drawing and the remaining four drawings are possible solutions.

A. Option A

B. Option B

C. Option C

D. Option D

Correct Answer: A

QUESTION 3

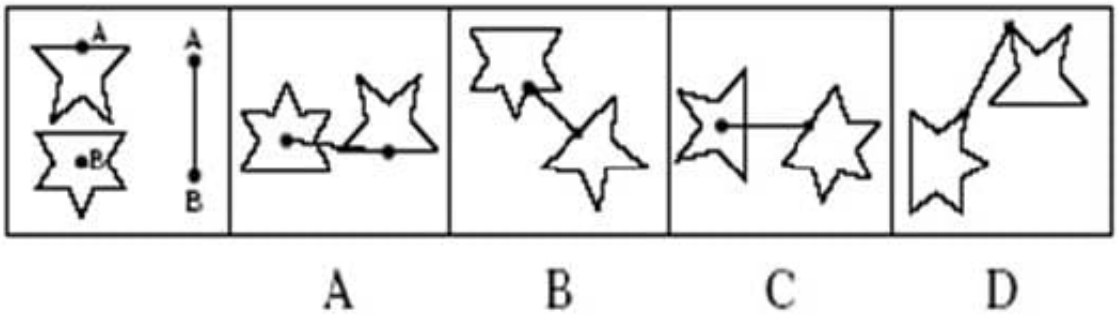

Determine which of the choices best solves the problem shown in the first picture. The problem is presented in the first drawing and the remaining four drawings are possible solutions.

A. Option A

B. Option B

C. Option C

D. Option D

Correct Answer: A

QUESTION 4

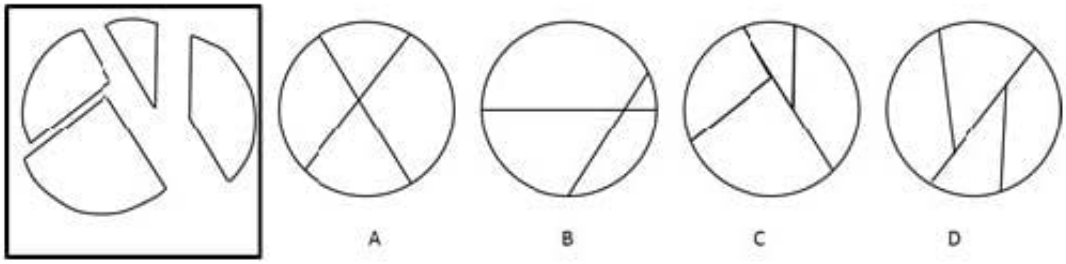

Which figure best shows how the objects in the left box will appear if they are fit together?

A. Option A

B. Option B

C. Option C

D. Option D

Correct Answer: C

QUESTION 5

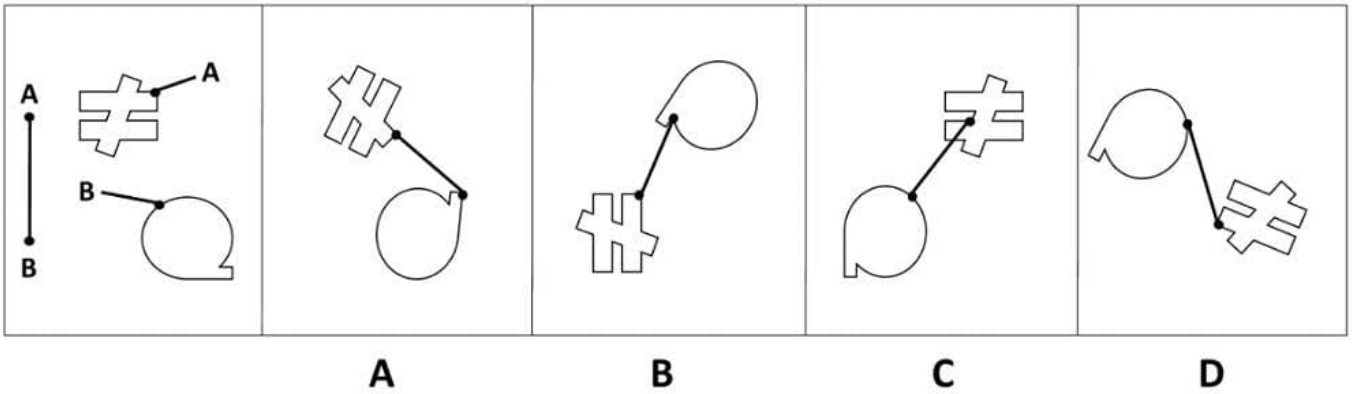

Which of these images best solves the problem in the first picture?

A. Option A

B. Option B

C. Option C

D. Option D

Correct Answer: D

Latest ASVAB-SECTION-9 Dumps | ASVAB-SECTION-9 VCE Dumps | ASVAB-SECTION-9 Exam Questions